Tell the time to the half hour

1 Match the clocks to the times.

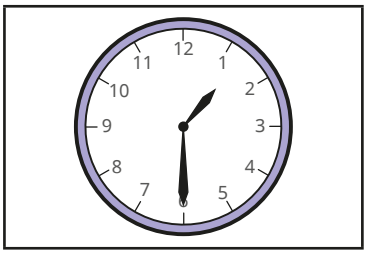

half past 7

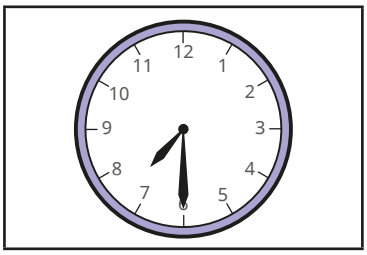

half past 10

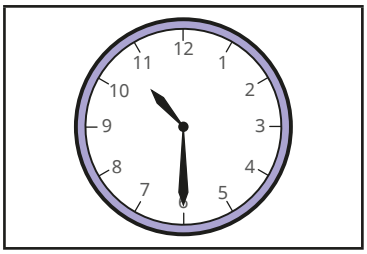

half past 1

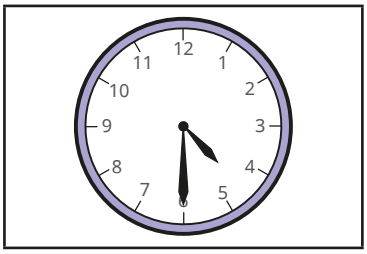

half past 4

© White Rose Education 2022

2 Draw hands on the clocks to show the times.

a)

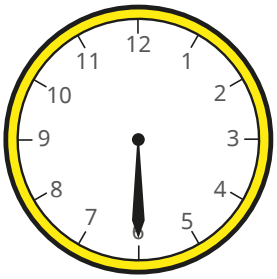

half past 9

c)

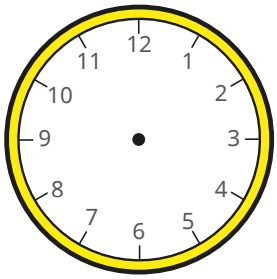

half past 3

b)

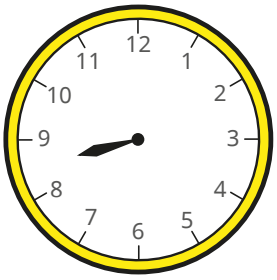

half past 8

d)

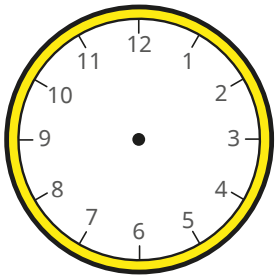

half past 11

3 Tick the time that matches each clock.

a)

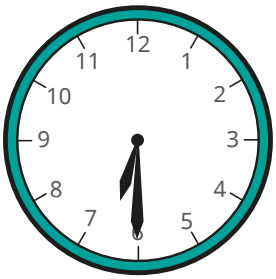

half past 7

half past 6

b)

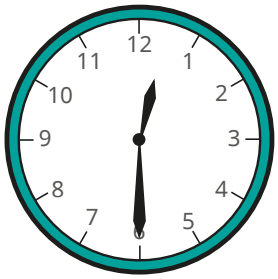

6 o'clock

half past 12

© White Rose Education 2022

4 Complete the pattern.

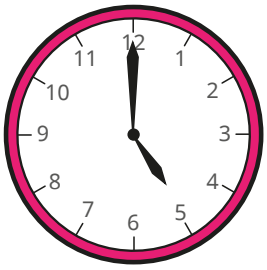

5 o'clock

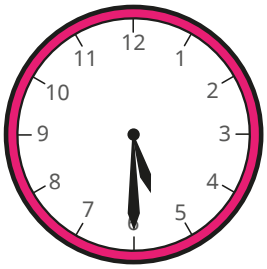

half past ☐

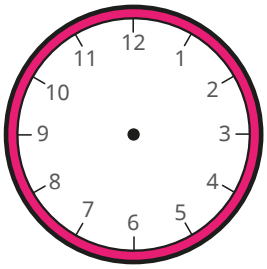

6 o'clock

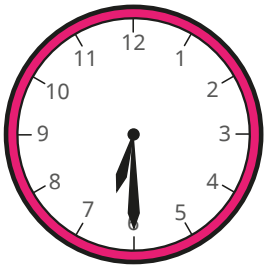

half past ☐

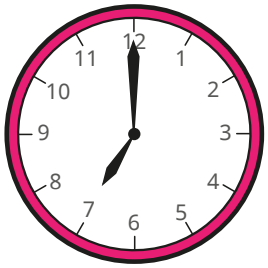

☐ o'clock

What time comes next?

© White Rose Education 2022