Tell the time to the hour

1 Match the clocks to the times.

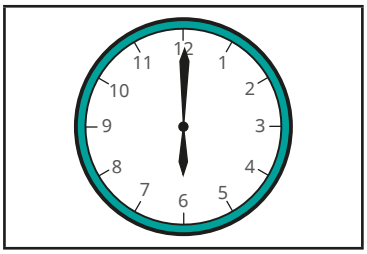

8 o'clock

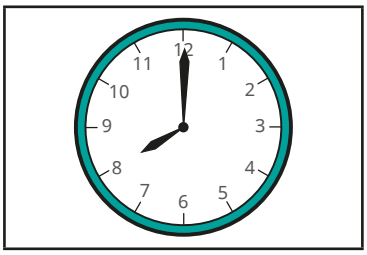

6 o'clock

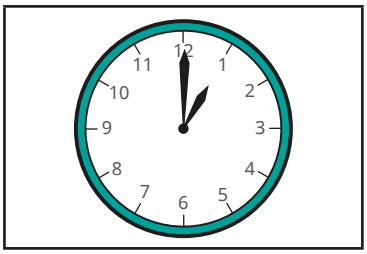

4 o'clock

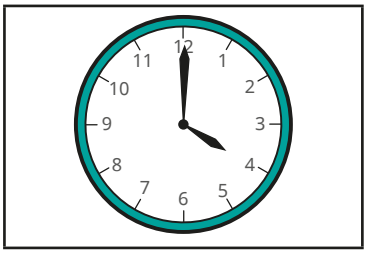

1 o'clock

© White Rose Education 2022

2 Complete the pattern.

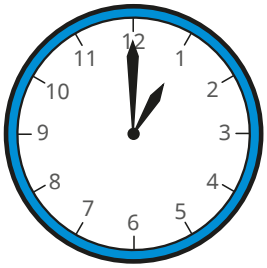

1 o'clock

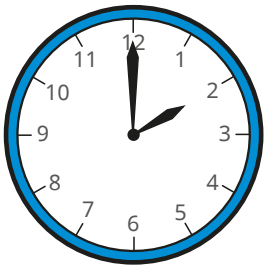

☐ o'clock

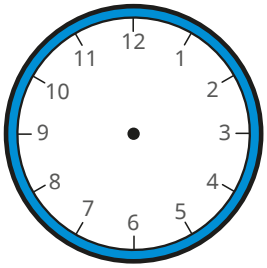

3 o'clock

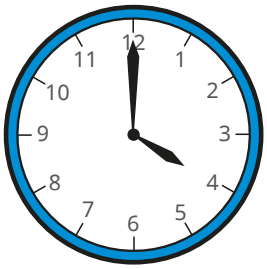

4 o'clock

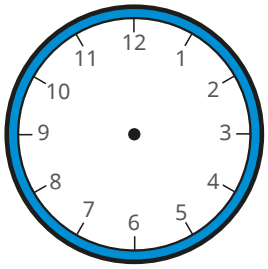

☐ o'clock

What time comes next?

© White Rose Education 2022

3 Tick the time that matches each clock.

a)

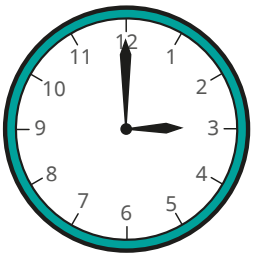

3 o'clock

12 o'clock

b)

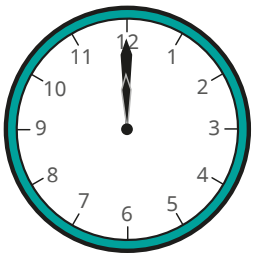

3 o'clock

12 o'clock

4 Tick the time that is more likely.

a) Mo goes to school.

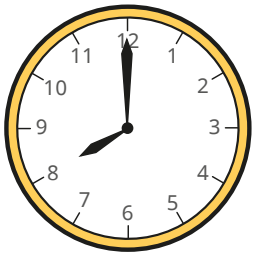

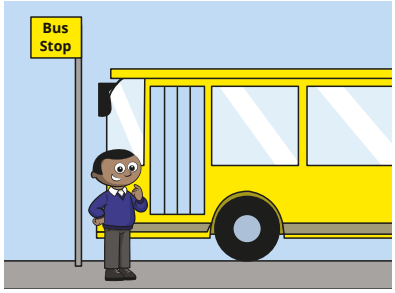

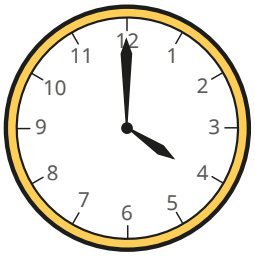

b) Mo goes to bed.

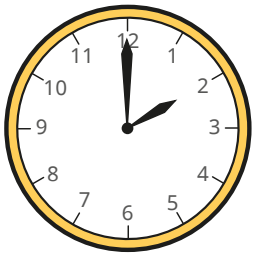

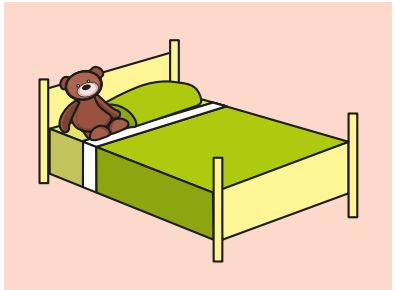

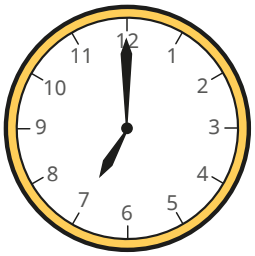

c) Mo has lunch.

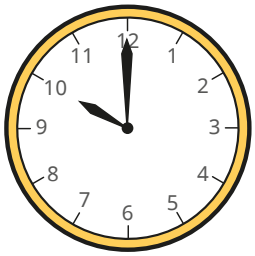

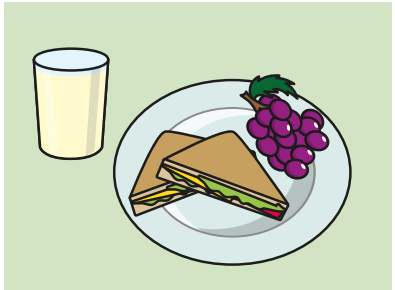

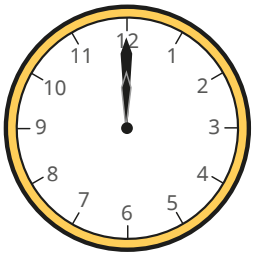

© White Rose Education 2022