Perimeter of Polygons

Calculate the perimeter of the following polygons.

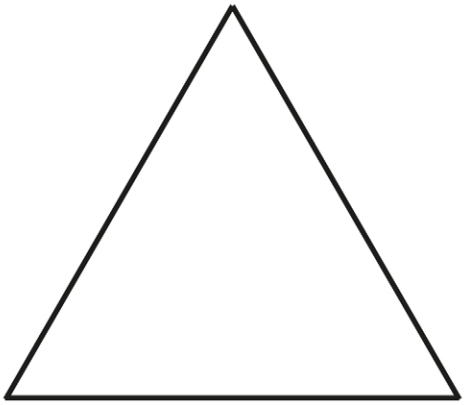

Perimeter_____cm

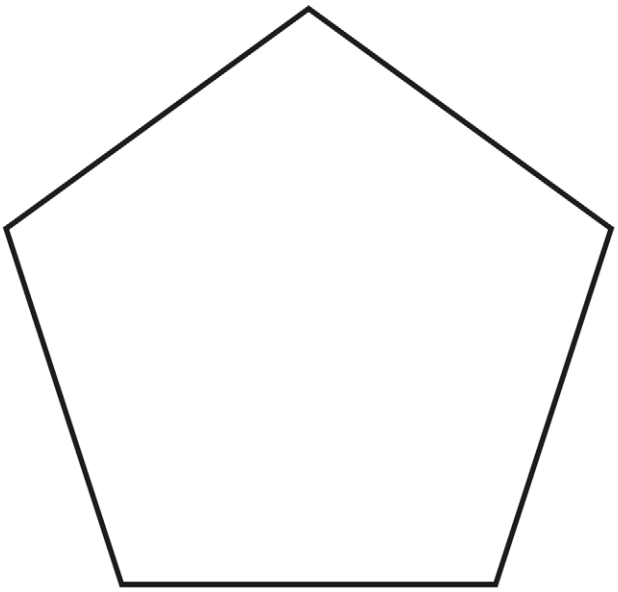

Perimeter_____cm

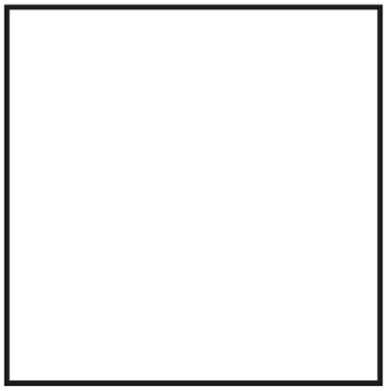

Perimeter_____cm

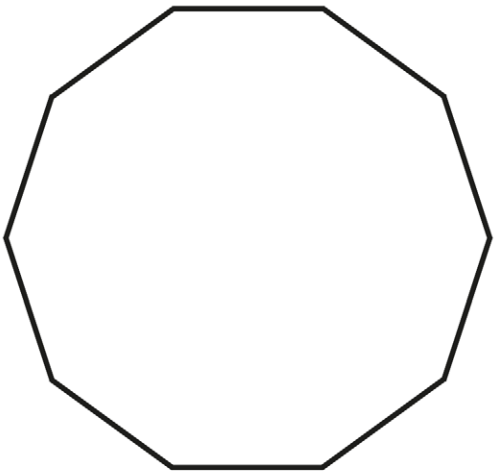

Perimeter_____cm

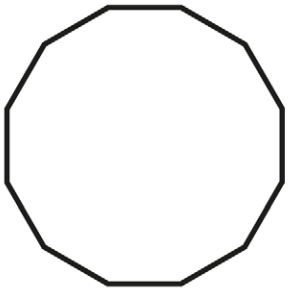

Perimeter_____cm

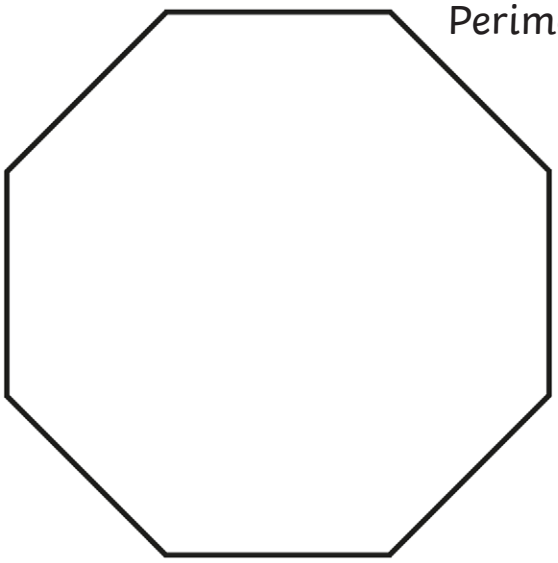

Perimeter_____cm

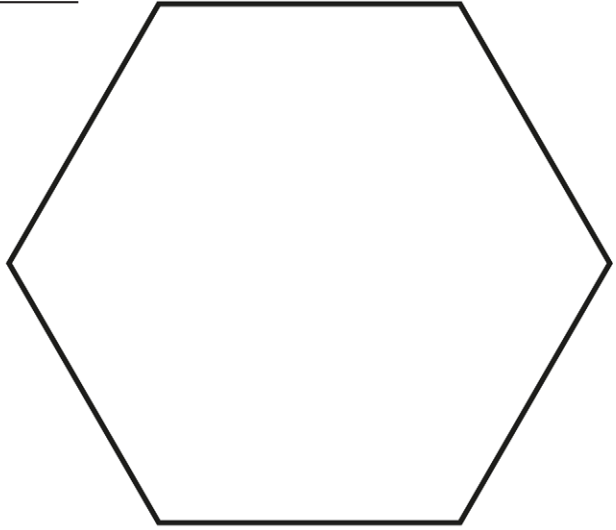

Perimeter_____cm

Please print actual size (100%), DO NOT "fit to page" or scale up/down.

twinkl

visit twinkl.com

twinkl Quality Standard Approved

Perimeter of Polygons

Calculate the perimeter of the following polygons.

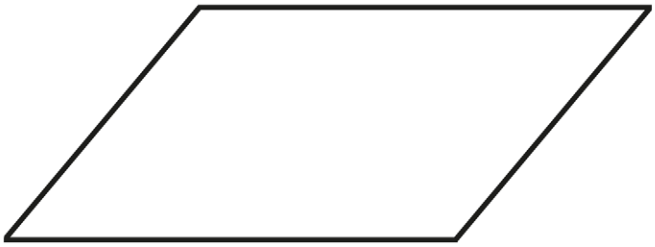

Perimeter_____cm

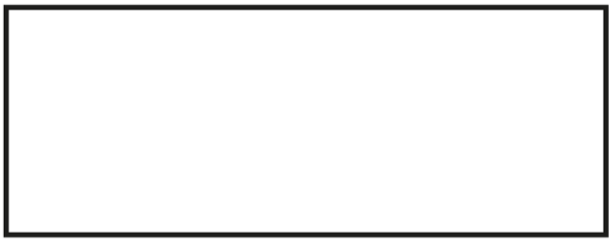

Perimeter_____cm

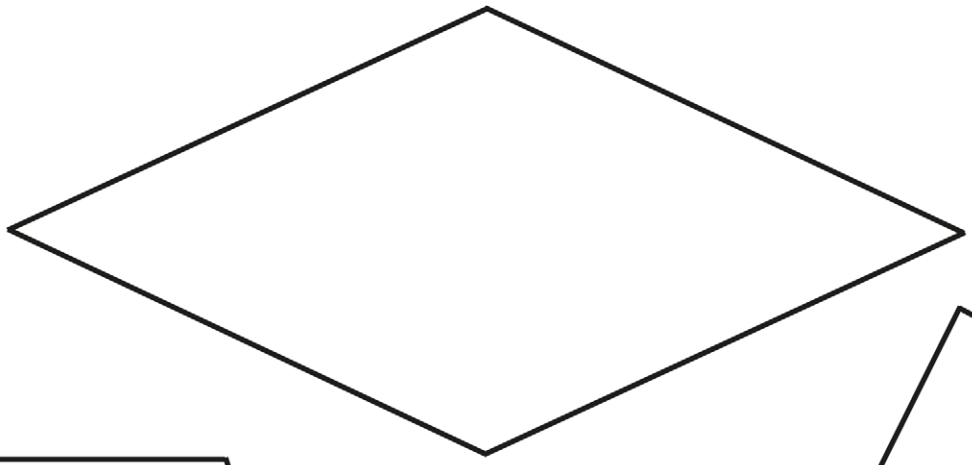

Perimeter_____cm

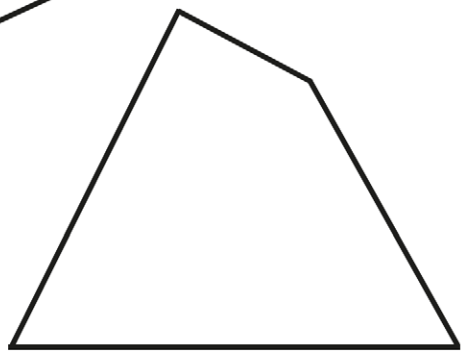

Perimeter_____cm

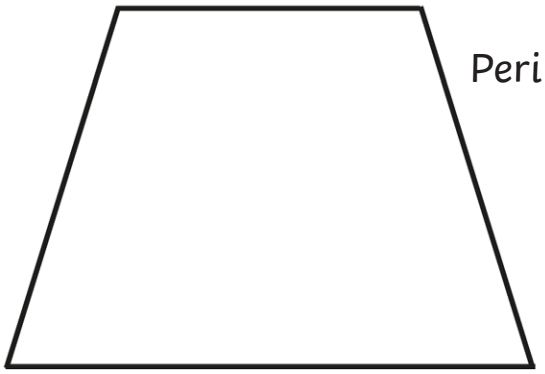

Perimeter_____cm

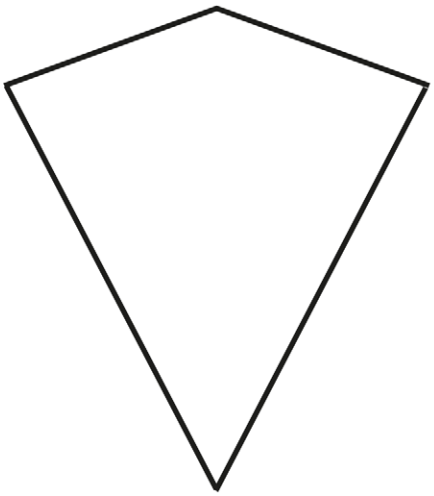

Perimeter_____cm

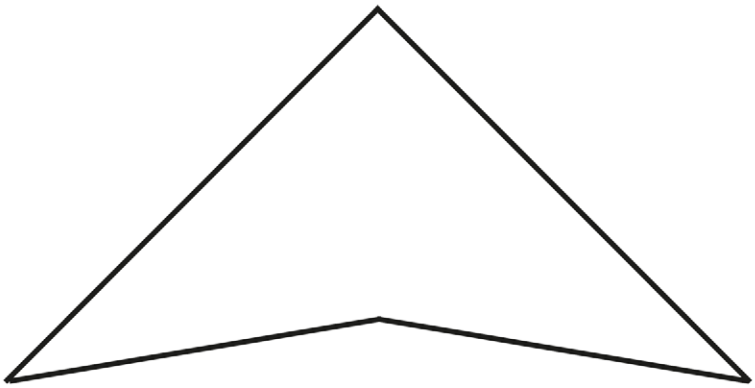

Perimeter_____cm

Please print actual size (100%), DO NOT "fit to page" or scale up/down.

twinkl

visit twinkl.com

twinkl Quality Standard Approved

Perimeter of Polygons

Calculate the perimeter of the following polygons.

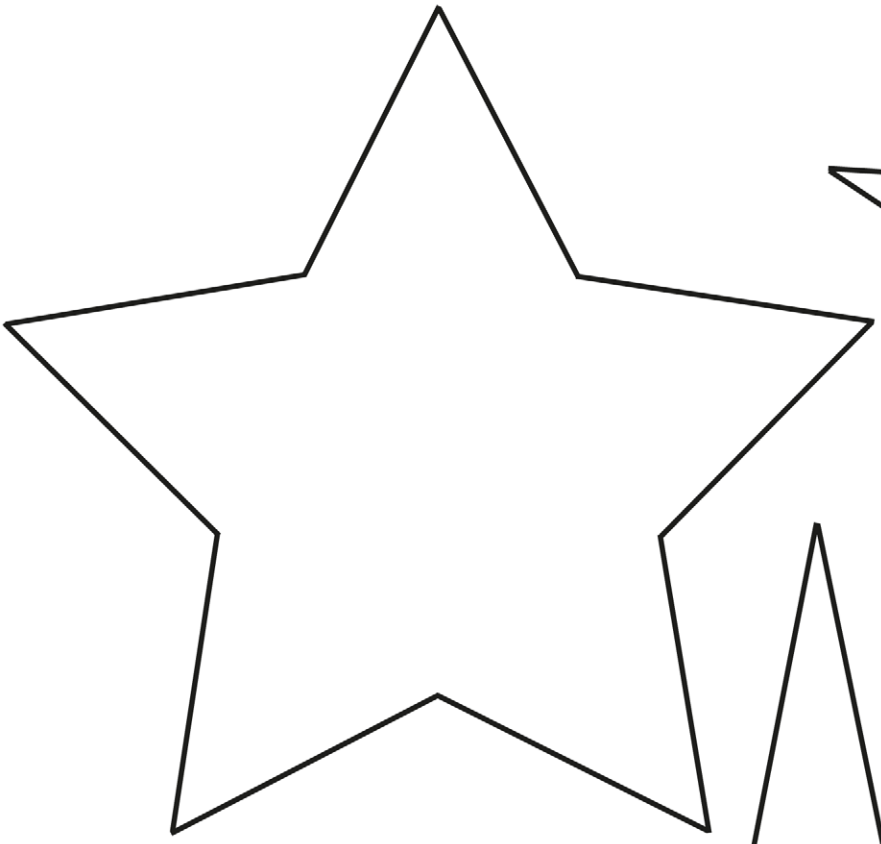

Perimeter_____cm

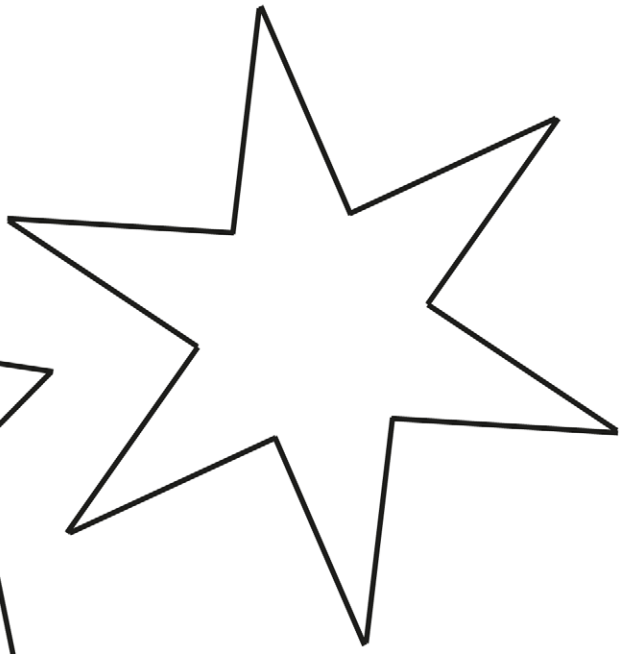

Perimeter_____cm

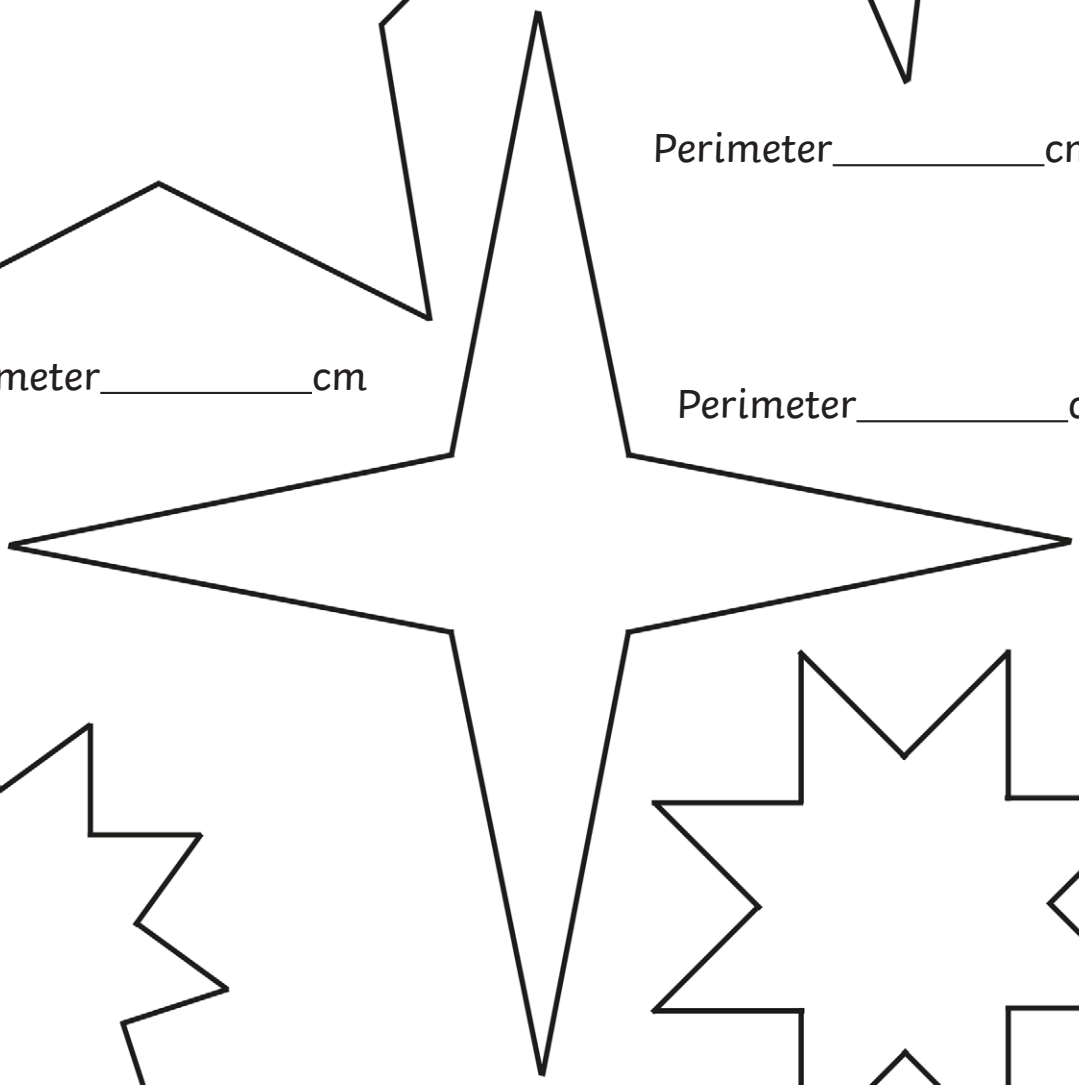

Perimeter_____cm

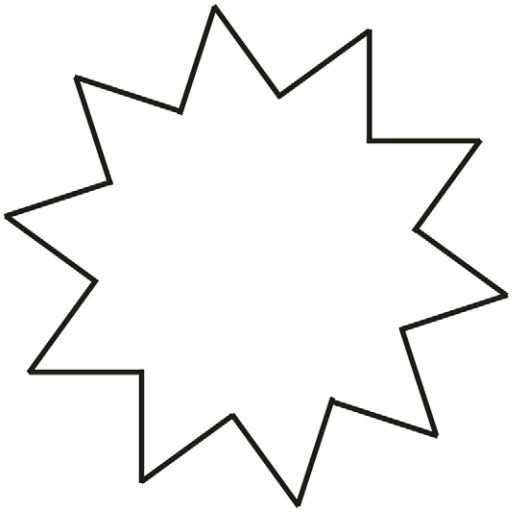

Perimeter_____cm

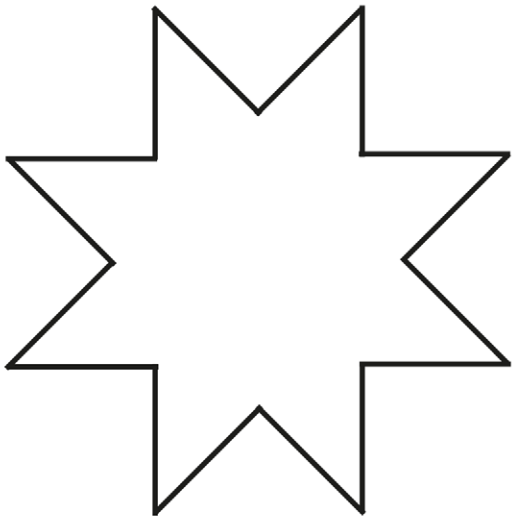

Perimeter_____cm

Please print actual size (100%), DO NOT "fit to page" or scale up/down.

twinkl

visit twinkl.com

twinkl Quality Standard Approved

Perimeter of Polygons – **Answers**

Page 1

Shape	Length of Sides	Perimeter
equilateral triangle	6cm	18cm
square	5cm	20cm
pentagon	5cm	25cm
hexagon	4 cm	24cm
octagon	3cm	24cm
decagon	2cm	20cm
dodecagon	1cm	12cm

Page 2

Shape	Length of Sides	Perimeter
parallelogram	6cm, 4cm	20cm
rhombus	7cm	28cm
isosceles trapezium	7cm, 5cm, 2cm, 4cm	21cm
rectangle	8cm, 3cm	22cm
trapezium	6cm, 5cm, 2cm, 4cm	17cm
kite	6cm, 3cm	18cm
parallelogram	7cm, 5cm	24cm

Page 3

Points on Star	Length of Sides	Perimeter
4	6cm	48cm
5	4cm	40cm
6	3cm	36cm
8	2cm	32cm
10	1.5cm	30cm